Topic Test 2 (20 minutes)

Transformations (non-calculator) - Higher

1 The sides of a square of side 5cm are enlarged by a scale factor 4

What is the scale factor of enlargement of its area?

Circle the correct answer.

[1 mark]

4 8 16 25

2 Which of these transformations produces a new shape that is **not** congruent to the original?

Circle the correct answer.

[1 mark]

Reflection Enlargement Rotation Translation

3

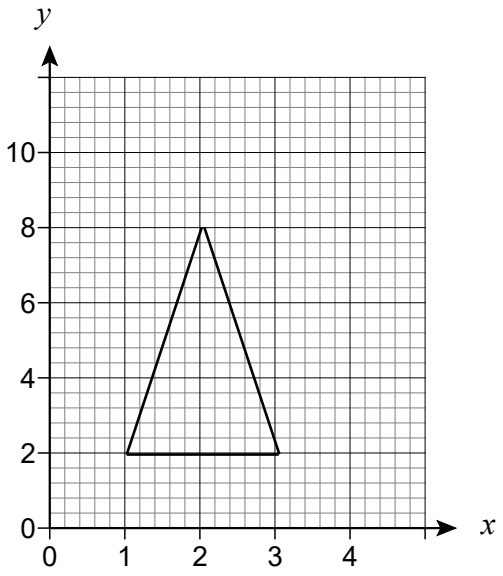

What is the equation of the line of symmetry of this shape?

Circle the correct answer.

[1 mark]

$y = 2$ $x = 2$ $y = 2 + x$ $y = 2x$

AQA Education (AQA) is a registered charity (number 1073334) and a company limited by guarantee registe
England and Wales (number 3644723). Our registered address is AQA, Devas Street, Manchester M15 6EX.

4

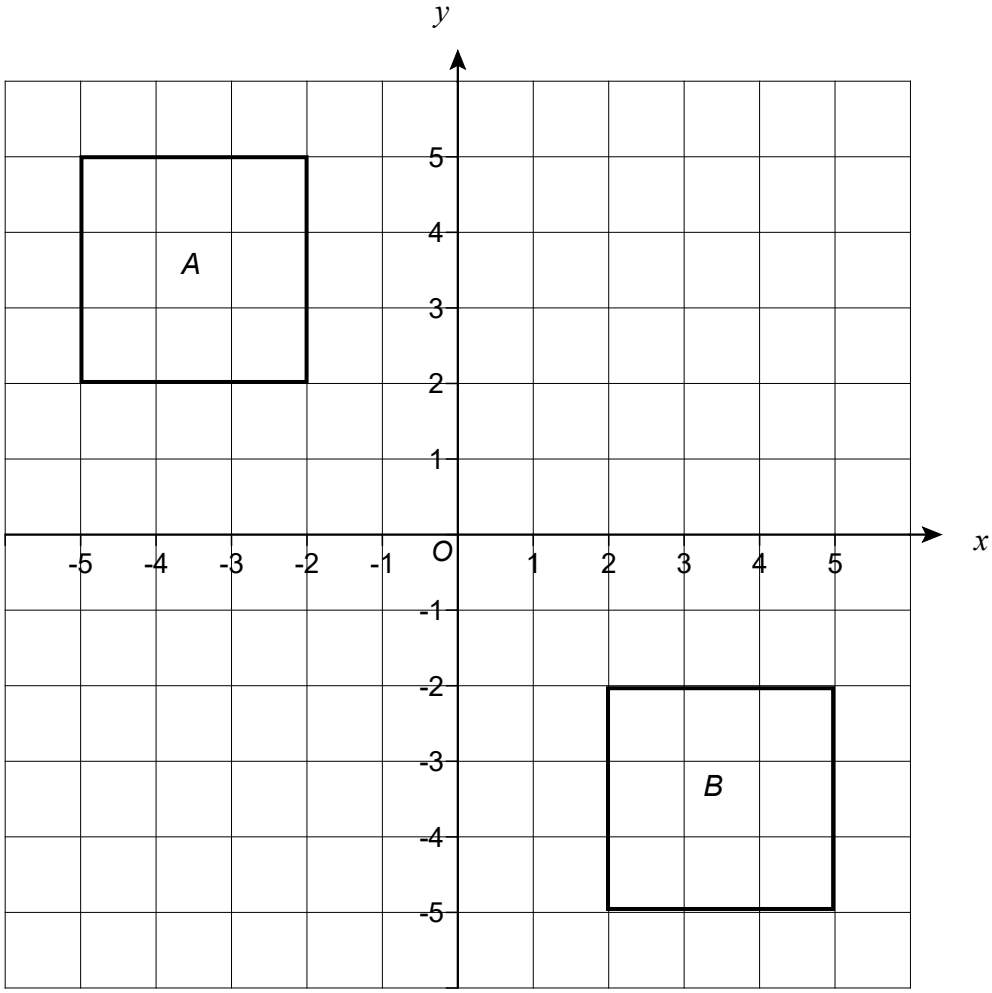

Describe fully the 3 **single** transformations that map square *A* onto *B*.

[6 marks]

Transformation 1

Transformation 2

Transformation 3

5

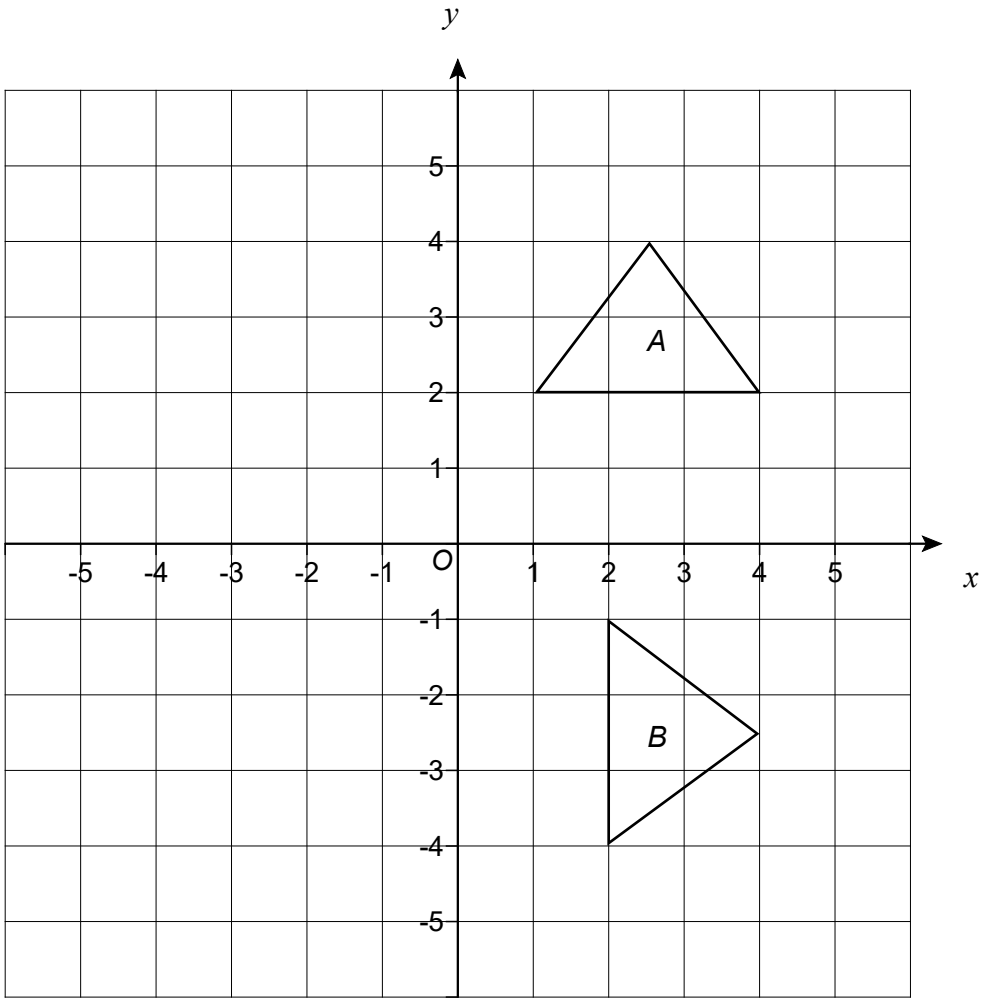

Triangle *A* is mapped onto triangle *B* by the double transformation

reflection in the y-axis

and

reflection in the line $y = x$

Describe the **single** transformation that maps triangle *A* onto triangle *B*.

[3 marks]

6

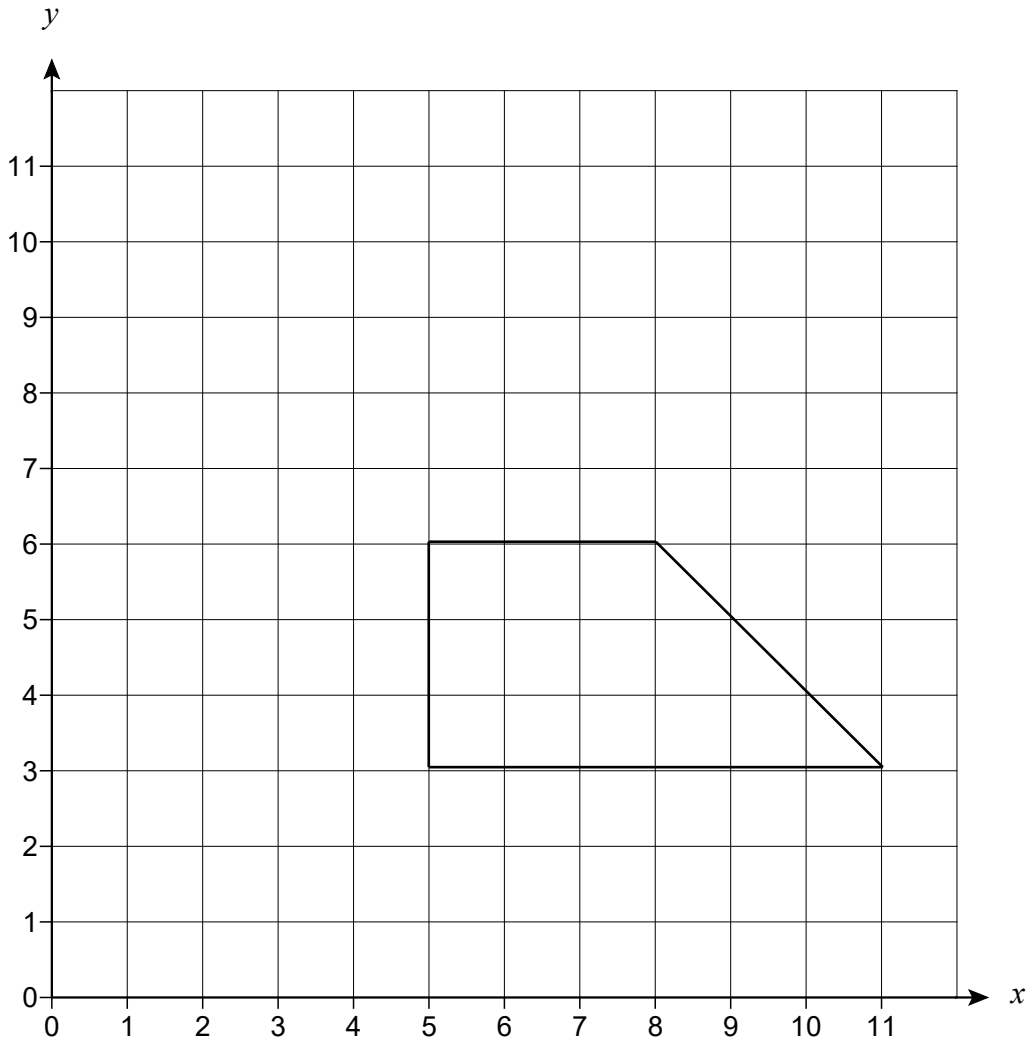

Enlarge the shape by a scale factor $\frac{1}{3}$ with centre of enlargement at (2, 0)

[3 marks]

7

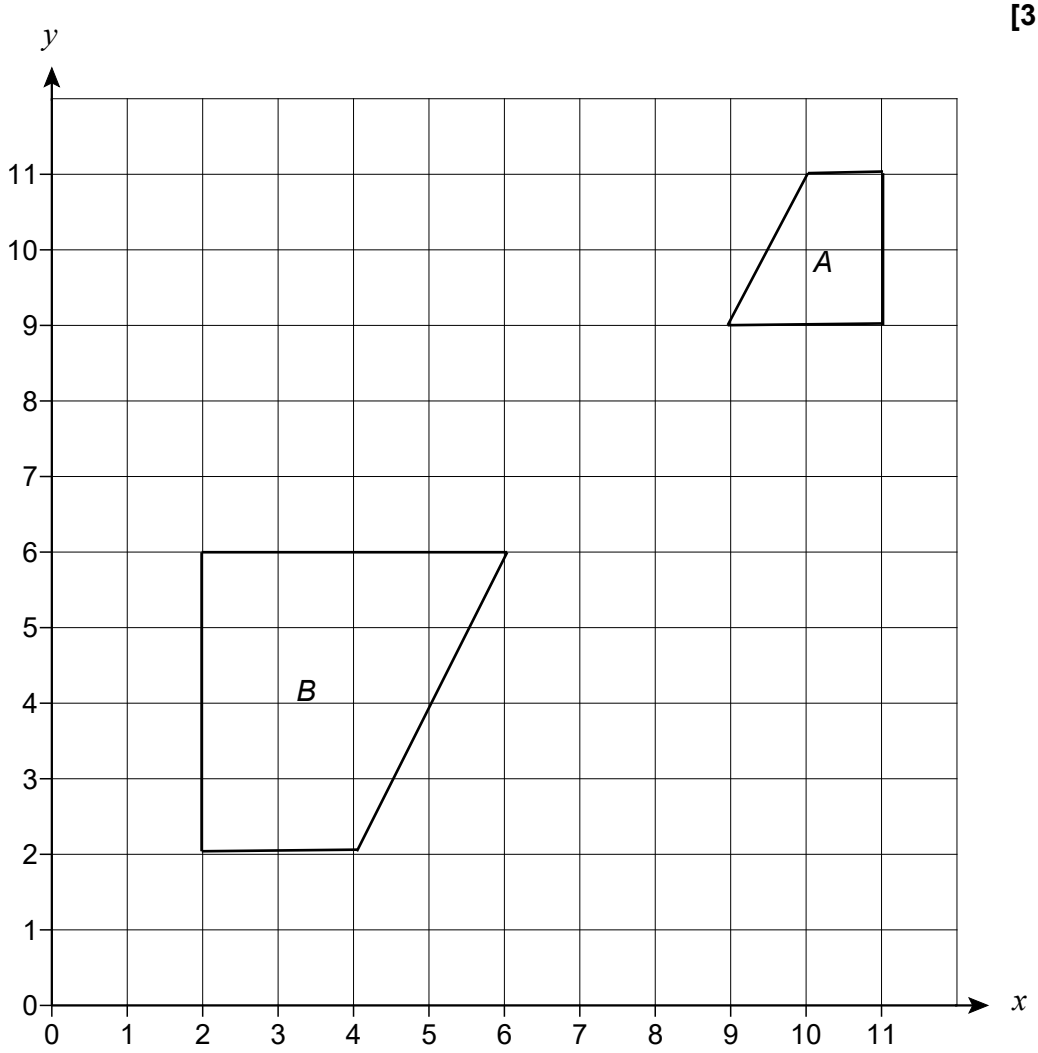

Describe the single transformation that maps shape *A* onto shape *B*.

[3 marks]

8 All the edges of a cuboid increase by length by 10%

Work out the percentage increase in the volume.

[2 marks]

Answer _____